1) Draw a vector representing $\frac{1}{2}$ on each of these number lines

a.

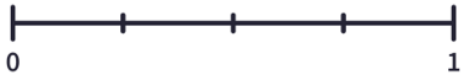

b.

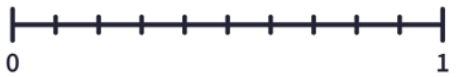

c.

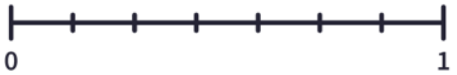

d.

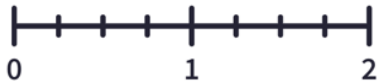

e.

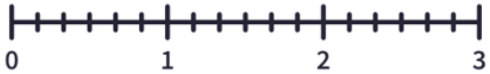

f.

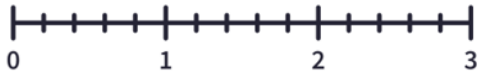

g.

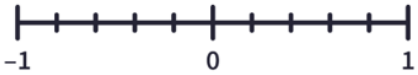

h.

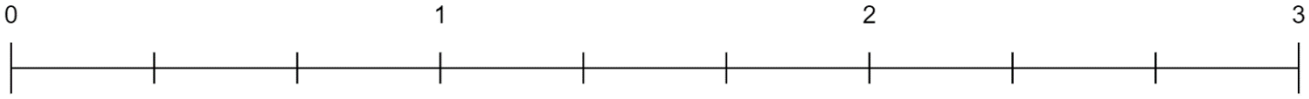

i.

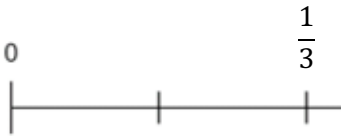

2) Write down the fraction indicated by the arrow on each number line

a.

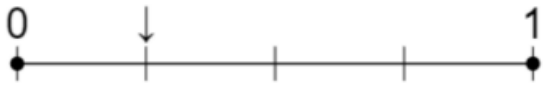

b.

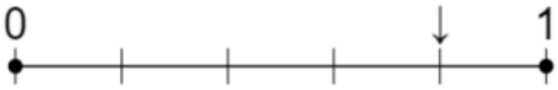

c.

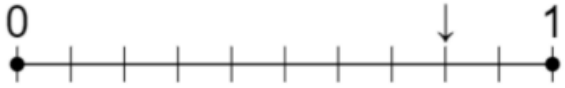

d.

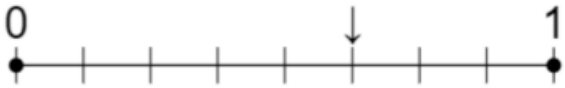

e.

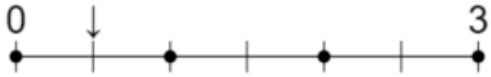

f.

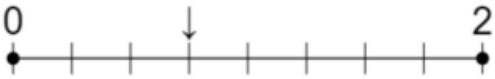

g.

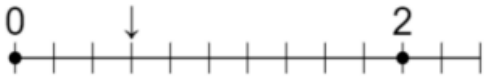

h.

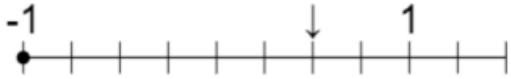

3) Label each marking on these number lines with an appropriate fraction

1.

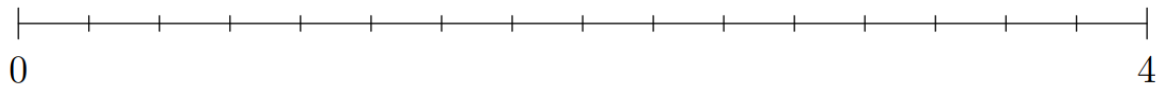

2.

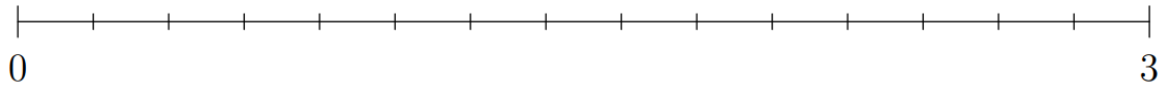

3.

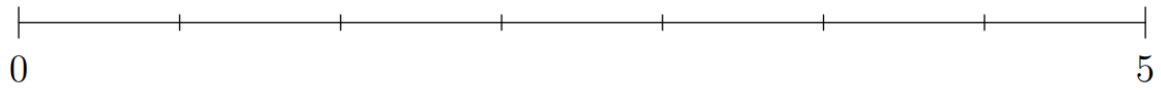

4.

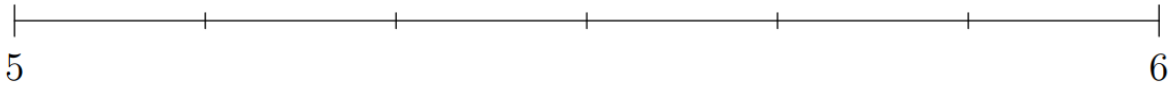

5.

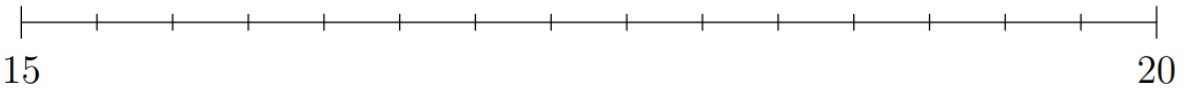

6.

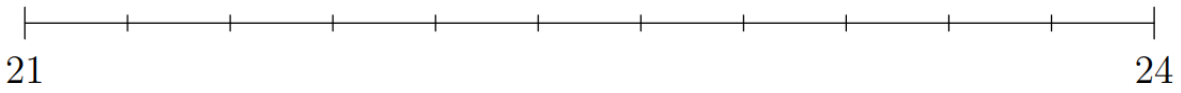

7.

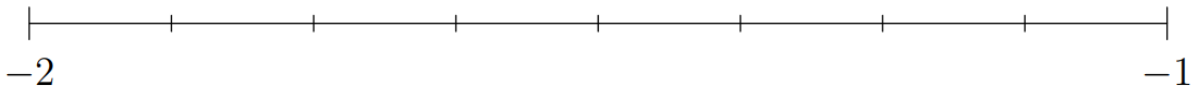

8.

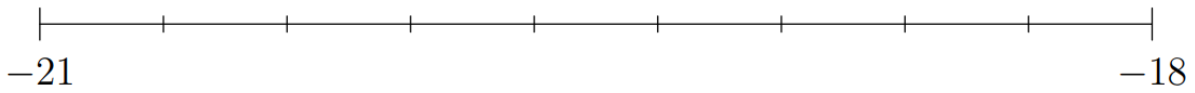